Year 3
Addition and Subtraction

Use known facts

What's the same and what's different?

6 + 4 =

60 + 40 =

66 + 4 =

666 + 4 =

600 + 400 =

Known facts and place value

282 + 7

I know that 2 + 7 = 9

So 282 + 7 = 289

Adjust

234 + 99 - add 100 then subtract 1

367 – 39 – subtract 40 then add 1

Estimate

141 + 58 is approximately 140 + 60

Representations to support addition and subtraction

These structures show the relationship between addition and subtraction.

Part-Part Whole Model

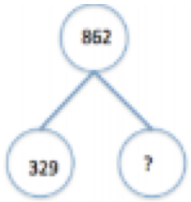

Bar M

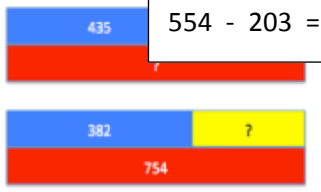

564 - 213 =
563 - 212 =
562 - 211 =
554 - 203 =

umber Lines

7 37 47 57 ? ?

Understand the inverse relationship between addition and subtraction.

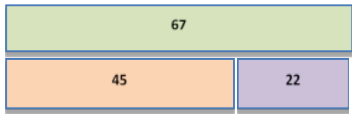

45 + 22 = 67 22 + 45 = 67

67 = 45 + ▯ ▯ = 2

▯ = 67 - 45 45 = 6

67 –

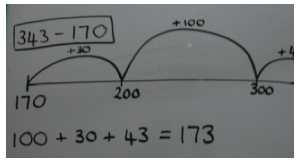

22 = 45 67 -

Subtraction as 'differen

Carl says 'If I add two numbers together I can check my answer by taking them away afterwards. So to check 123 + 14, I can do 14 -123. 'Is he right? Explain your answer.

Fluency

Add three numbers to total 247

__+__+__ = 247

Now find a different three numbers

Money Problems

Shivam buys 2 pencils that cost 29p each. How much change will he get from £1?

Know pairs of numbers that total 100 and derived subtraction facts

10 74 + ▯ 43 + ▯ 100

10

Use the correct vocabulary

plus, add, total, increase, amount, sum, addition, minus, subtract, take away, less

diff

calc

Pr

3 n

ate

bar

Fin

Investigate - True or False?

2 odd numbers add up to make an even number.

3 odd numbers add up to make an even number.

Investigate

How many different rectangles can you draw with a perimeter of 20cm?

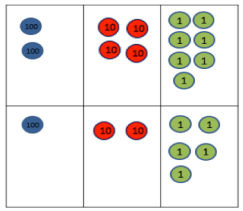

We can use equipment to find the total of 2 numbers. This supports the conceptual understanding before moving to formal methods.

leading to

H	T	O	
200	40	7	
+ 100	20	5	
300	60	12	= 372

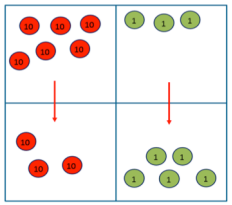

	90	8
-	30	5
	60	3

Equipment can also support subtraction.